EduSahara™ Assignment

Name : Decimal Diagram Problems

Chapter : Fractions, Decimals and Rational Numbers

Grade : SSC Grade VII

License : Non Commercial Use

1.

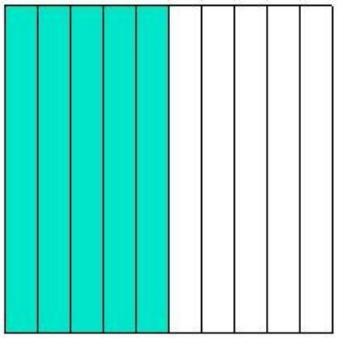

What is the decimal number represented by the shaded region?

(i) 0.7 (ii) 0.5 (iii) 0.4 (iv) 0.6 (v) 0.3

2.

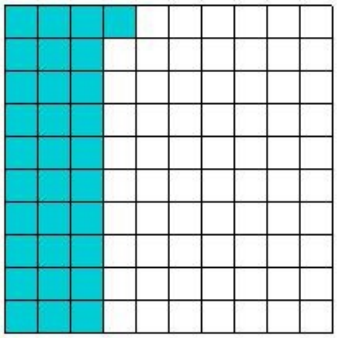

What is the decimal number represented by the shaded region?

(i) 0.11 (ii) 0.41 (iii) 0.31 (iv) 0.21 (v) 0.51

3.

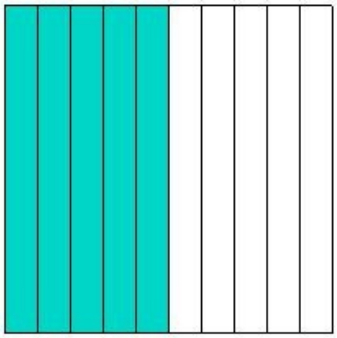

What is the decimal number represented by the shaded region?

(i) 0.7 (ii) 0.3 (iii) 0.4 (iv) 0.6 (v) 0.5

4.

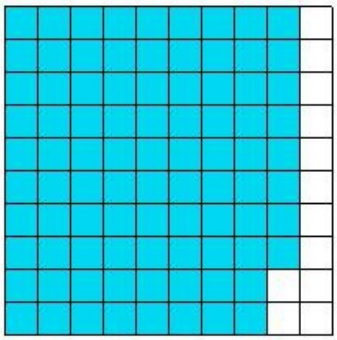

What is the decimal number represented by the shaded region?

(i) 1.08 (ii) 0.98 (iii) 0.88 (iv) 0.68 (v) 0.78

5.

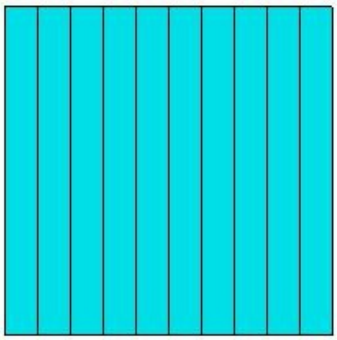

What is the decimal number represented by the shaded region?

(i) 1.1 (ii) 1.2 (iii) 1 (iv) 0.8 (v) 0.9

6.

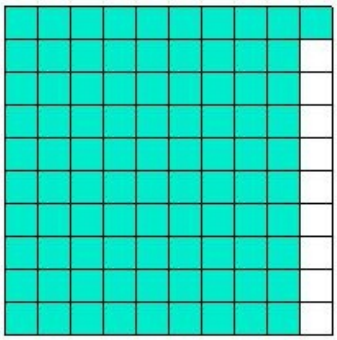

What is the decimal number represented by the shaded region?

(i) 0.81 (ii) 0.71 (iii) 0.91 (iv) 1.01 (v) 1.11

Assignment Key

1) (ii)	2) (iii)	3) (v)	4) (iii)	5) (iii)	6) (iii)

Copyright © Small Systems Computing Pvt. Ltd.